Dream Holidays

Comprehension

English Year 3 & Year 4: Retrieve and record information from fiction and non-fiction. More resources with this objective.

Section A Answer a range of multiple choice questions
Section B Use information in the text to identify true or false statements
Section C Complete missing parts of a chart using information from the text
Section D Find and copy words from the text

Packing Challenge

Mathematics Year 3: Add and subtract numbers with up to three digits, using formal written methods of columnar addition and subtraction. More resources with this objective.
Mathematics Year 4: Add and subtract numbers with up to 4 digits using the formal written methods of columnar addition and subtraction where appropriate. More resources with this objective.

Section A Find 3 different items that total 20 kg
Section B Find 3 different items that total 1000g by adding multiples of 100
Section C Find 4 different items that total 1000g
Section D Find 4 different items that total 10,000g

Ordering Weights

Mathematics Year 3: Measure, compare, add and subtract: lengths (m/cm/mm); mass (kg/g); volume/capacity (l/ml). More resources with this objective.
Mathematics Year 4: Convert between different units of measure [for example, kilometre to metre; hour to minute]. More resources with this objective.
Section A Order 2 digit numbers from lightest to heaviest
Section B Order 3 digit numbers from heaviest to lightest
Section C Order 4 digit numbers from lightest to heaviest
Section D Order mixed weights (g and kg) from heaviest to lightest

© Classroom Secrets Limited 2017
Like this? Find more Activity Booklets here.

Dream Holidays

Compass Points

Geography KS2: Use the eight points of a compass, four and six-figure grid references, symbols and key (including the use of Ordnance Survey maps) to build their knowledge of the United Kingdom and the wider world. More resources with this objective.

Section A Use four compass points to make quarter, half, three quarter and complete turns clockwise and anti-clockwise
Section B Use four compass points to turn 90, 180, 270 and 360 degrees clockwise or anti-clockwise
Section C Use 8 compass points to turn 90, 180, 270 and 360 degrees clockwise or anti-clockwise
Section D Use 8 compass points to make turns of multiples of 45 degrees; clockwise and anti-clockwise

Grid References

Geography KS2: Use the eight points of a compass, four and six-figure grid references, symbols and key (including the use of Ordnance Survey maps) to build their knowledge of the United Kingdom and the wider world. More resources with this objective.

Section A Use 4 figure grid references to write letters in the correct place on the grid
Section B Write down the 4 figure grid references of each object
Section C Write down the 6 figure grid references of each object with all numbers on the axis given for support
Section D Write down the 6 figure grid references of each object

Did you like this resource? Don't forget to review it on our website.

© Classroom Secrets Limited 2017
Like this? Find more Activity Booklets here.

Dream Holidays

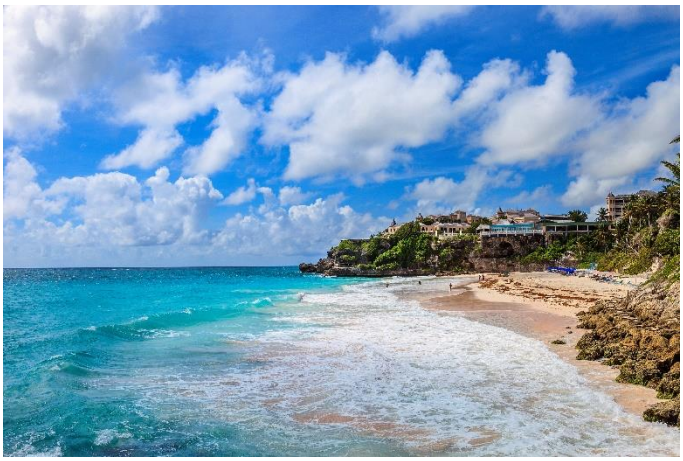

Barbados is an island in the Caribbean. It is famous for its white sandy beaches and clear blue water. It is also well-known for playing cricket and eating afternoon tea. Barbados is the perfect place to visit if you enjoy relaxing in the sunshine.

Wilton Barbados Resort

Rating: ★★★★★
Location: Bridgetown
Facilities: 2 private beaches, 5 restaurants, 3 outdoor pools, 1 enormous water slide, kids club, WiFi
Sights: Limestone Cavern and the Barbados Museum
Price: £82 per person, per night
Offers: Breakfast is included

Coconut Tree Hotel

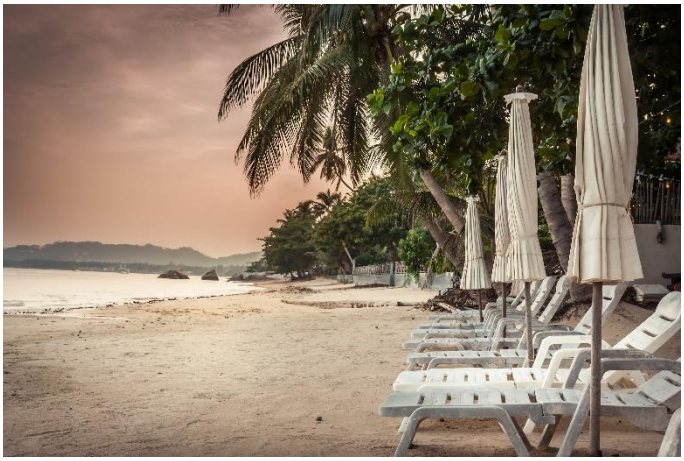

Rating: ★★★
Location: Christ Church
Facilities: 1 public beach, 2 restaurants, 1 outdoor pool, soft play area, games room, sea views, WiFi
Sights: Historic buildings and stunning coastline
Price: £56 per person, per night
Offers: Free bathrobes

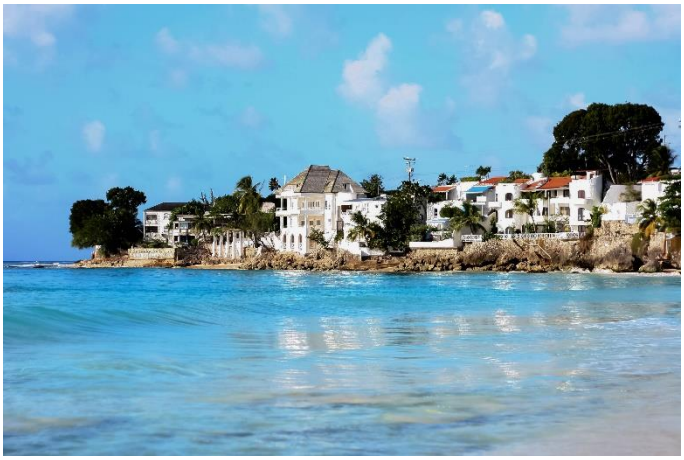

White Sands Beach Resort

Rating: ★★★★
Location: Fitts Village
Facilities: 1 private beach, 3 restaurants, 2 outdoor pools, dive and snorkel centre, horse riding, car and bike hire, hot tub, WiFi
Sights: Paradise Beach
Price: £72 per person, per night
Offers: Book now and get 2 nights free

© Classroom Secrets Limited 2017
Like this? Find more Activity Booklets here.

Dream Holidays – Comprehension

Section A

These hotels are on the island of...

Britain	Bermuda	Barbados	Barra

Wilton Barbados Resort has got...

2 stars	3 stars	4 stars	5 stars

White Sands Beach Resort is in...

Christ Church	Fitts Village	Bridgetown	Bermuda

The Coconut Tree Hotel has a...

soft play area	snorkel centre	water slide	riding school

Barbados well-known for playing...

football	rugby	snooker	cricket

If you stay at the Wilton Barbados Resort, you can visit the...

airport	museum	riding stables	dive centre

Section B

Use the information in the text to decide whether these statements are true or false.

	True	False
Barbados is famous for its white, sandy beaches.		
Barbados is the place to visit if you enjoy staying indoors.		
The Wilton Barbados Resort has 2 private beaches.		
The Coconut Tree Hotel has 2 outdoor pools.		
White Sands Beach Resort has 4 restaurants.		
Barbados is well-known for eating afternoon tea.		

Like this? Find more Activity Booklets here.

© Classroom Secrets Limited 2017

Section C

Complete this chart using information from the text.

Hotel	Cost	Facilities	Offers
Wilton Barbados Resort			
	£56		Free bathrobes
		1 beach, 3 restaurants, 2 outdoor pools, dive and snorkel centre, horse riding, car and bike hire, WiFi	

Section D

Find and copy a word that means the same as 'famous'.

Find and copy a word in the text that means the same as 'beautiful'.

Find and copy a word in the text that means the same as 'not public'.

Find and copy a word in the text that means the same as 'old'.

© Classroom Secrets Limited 2017

Like this? Find more Activity Booklets here.

Dream Holidays – Packing Challenge

It's time to pack your bags. Choose 3 items for each bag that add up to the total weight as shown. You must include different items in each bag.

Section A

Choice of Items to Pack:

Item	Weight
shoes	4kg
t-shirts	5kg
shorts	8kg
dresses	4kg
jumpers	7kg
coat	8kg
underwear	3kg
swimwear	2kg
trousers	9kg
sun protection	1kg

Bag 1

Item	Weight
Total weight: 20kg	

Bag 2

Item	Weight
Total weight: 20kg	

Section B

Choice of Items to Pack:

Item	Weight
jackets	600g
t-shirts	300g
shorts	500g
caps	200g
wetsuit	400g
hoodie	200g
magazine	100g
towels	500g
snorkel and flippers	400g
snacks	300g

Bag 1

Item	Weight
Total weight: 1000g	

Bag 2

Item	Weight
Total weight: 1000g	

© Classroom Secrets Limited 2017

Like this? Find more Activity Booklets here.

Find the combination of items that add up to the total weight as shown. You must include different items in each bag.

Section C

Choice of Items to Pack:

Item	Weight
trainers	450g
books	457g
flipflops	70g
caps	150g
sun cream	30g
shorts	346g
toiletries	745g
coat	270g
wetsuit	130g
towels	155g

Bag 1

Item	Weight
Total weight: 1000g	

Bag 2

Item	Weight
Total weight: 1000g	

Section D

Choice of Items to Pack:

Item	Weight
shoes	5640g
flippers and snorkel	1235g
trousers	3620g
shorts	1001g
hoodies	2650g
toiletries	1454g
coats	1956g
wetsuit	2023g
electrical items	475g
towels	2970g

Bag 1

Item	Weight
Total weight: 10,000g	

Bag 2

Item	Weight
Total weight: 10,000g	

Like this? Find more Activity Booklets here.

© Classroom Secrets Limited 2017

Dream Holidays – Ordering Weights

Section A

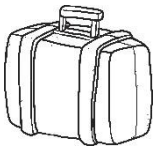

Order these weights from lightest to heaviest.

24g	15g	98g	11g	89g
67g	78g	34g	43g	29g
89g	99g	98g	79g	97g
92g	29g	21g	12g	91g

Section B

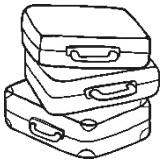

Order these weights from heaviest to lightest.

669g	876g	563g	345g	723g
363g	636g	336g	663g	633g
822g	228g	828g	882g	282g
313g	131g	331g	113g	311g

Like this? Find more Activity Booklets here.

© Classroom Secrets Limited 2017

Section C

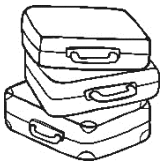

Order these weights from lightest to heaviest.

3425g	2345g	3245g	2435g	2453g
5655g	5665g	5565g	5556g	5656g
6660g	6606g	6060g	6006g	6600g
9919g	9911g	9991g	9119g	9191g

Section D

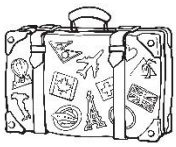

Order these weights from heaviest to lightest.

1kg	500g	1.5kg	900g	2kg
900g	2300g	1.8kg	1.1kg	1700g
1800g	7.6kg	2000g	6700g	1.9kg
9.9kg	5.6kg	6500g	9990g	10kg

© Classroom Secrets Limited 2017

Like this? Find more Activity Booklets here.

Dream Holidays - Compass Points

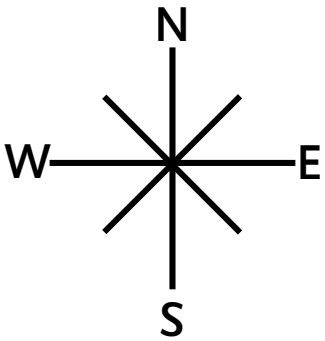

Use the compass to help you follow the directions below. Work out which direction you will end up facing facing.

Section A

Starting Direction	End Direction
Face north. Make a half turn clockwise.	
Face north. Make a quarter turn clockwise.	
Face north. Make a three quarter turn clockwise.	
Face south. Make a half turn anti-clockwise.	
Face west. Make a quarter turn anti-clockwise.	

Section B

Starting Direction	End Direction
Face south. Turn 180 degrees clockwise.	
Face east. Turn 90 degrees anti-clockwise.	
Face north. Turn 270 degrees clockwise.	
Face west. Turn 360 degrees anti-clockwise.	
Face east. Turn 270 degrees anti-clockwise.	

Like this? Find more Activity Booklets here.

© Classroom Secrets Limited 2017

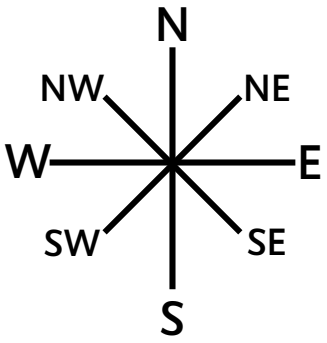

Use the compass to help you follow the directions below. Work out which direction you will end up facing facing.

Section C

Starting Direction	End Direction
Face north east. Turn 180 degrees clockwise.	
Face north west. Turn 360 degrees anti-clockwise.	
Face south east. Turn 90 degrees clockwise.	
Face south east. Turn 270 degrees clockwise.	
Face north east. Turn 270 degrees anti-clockwise.	

Section D

Starting Direction	End Direction
Face north. Turn 135 degrees clockwise.	
Face south west. Turn 45 degrees anti-clockwise.	
Face north east. Turn 90 degrees anti-clockwise.	
Face south west. Turn 135 degrees anti-clockwise.	
Face west. Turn 315 degrees clockwise.	

Like this? Find more Activity Booklets here.
© Classroom Secrets Limited 2017

Dream Holidays – Grid References

Section A

Place the letter in the correct place on the grid.

27							
26							
25							
24							
23							
22							
21							
	05	06	07	08	09	10	11

Letter	Grid Reference
A	0626
B	1127
C	0723
D	0521
E	1121
F	0925

Section B

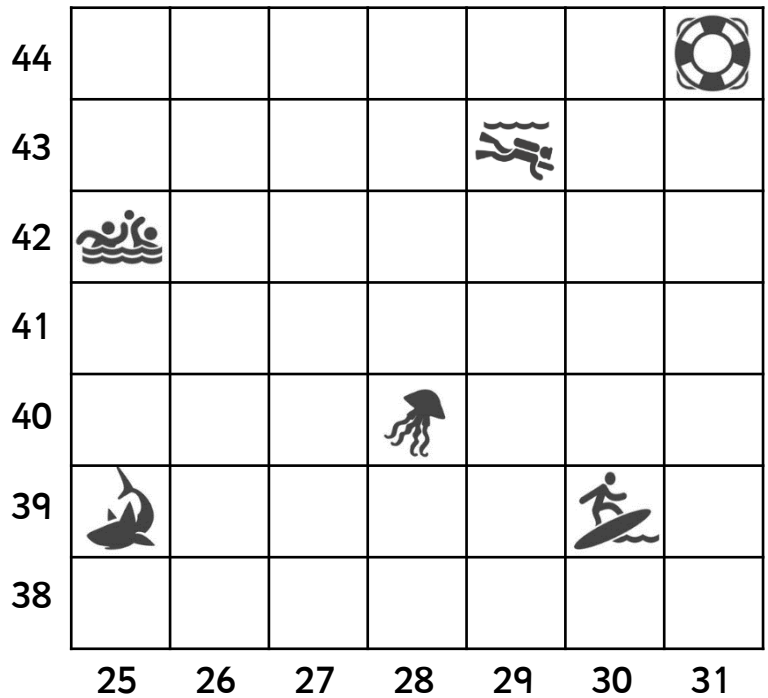

Write down the 4 figure grid reference for each symbol.

Symbol	Grid Reference
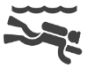	
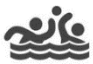	
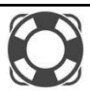	
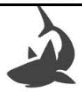	
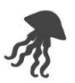	
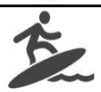	

Like this? Find more Activity Booklets here.

© Classroom Secrets Limited 2017

Section C

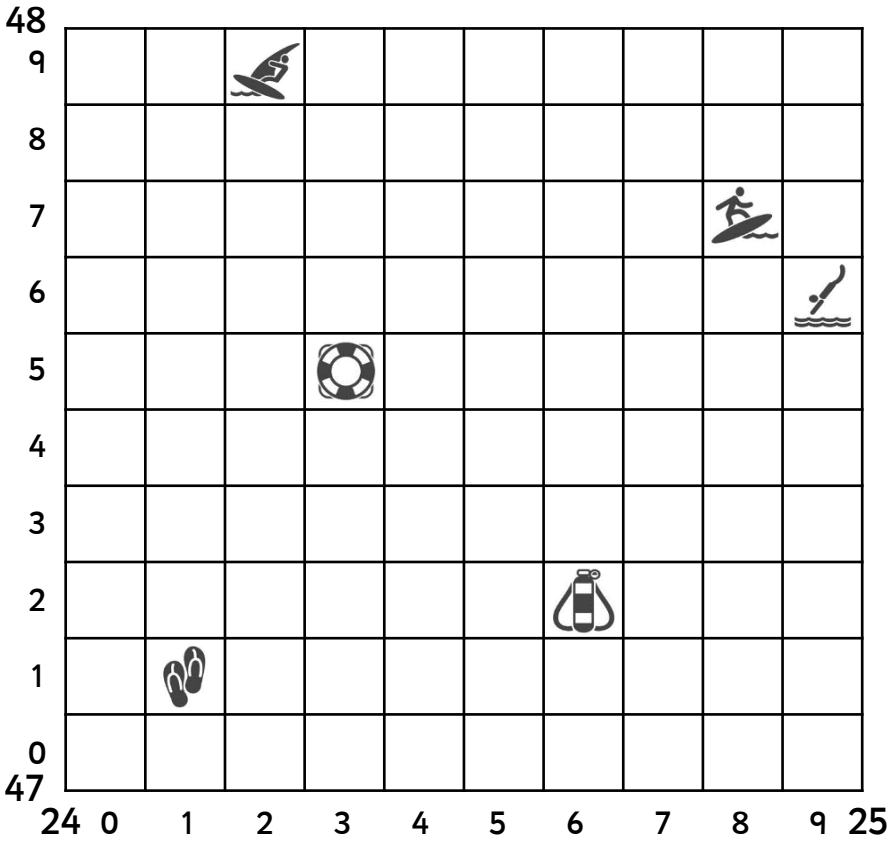

Write down the 6 figure grid reference for each symbol.

Symbol	Grid Reference

Section D

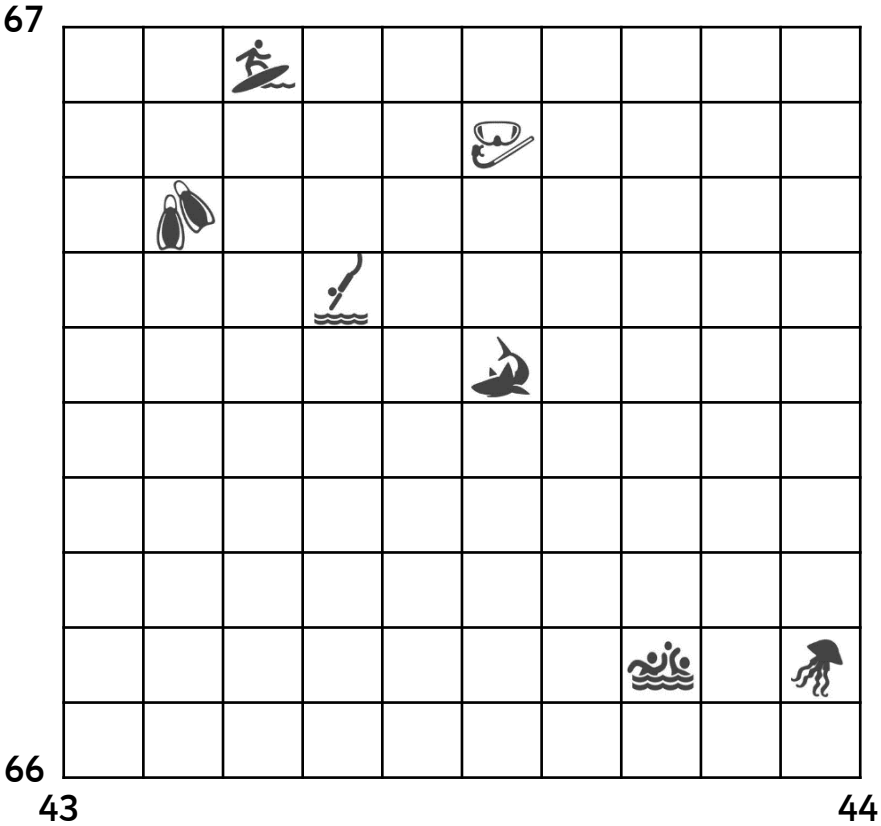

Write down the 6 figure grid reference for each symbol.

Symbol	Grid Reference

© Classroom Secrets Limited 2017

Like this? Find more Activity Booklets here.

Dream Holidays – Comprehension

Section A

These hotels are on the island of...

Britain	Bermuda	Barbados	Barra

Wilton Barbados Resort has got...

2 stars	3 stars	4 stars	5 stars

White Sands Beach Resort is in...

Christ Church	Fitts Village	Bridgetown	Bermuda

The Coconut Tree Hotel has a...

soft play area	snorkel centre	water slide	riding school

Barbados well-known for playing...

football	rugby	snooker	cricket

If you stay at the Wilton Barbados Resort, you can visit the...

airport	museum	riding stables	dive centre

Section B

Use the information in the text to decide whether these statements are true or false.

	True	False
Barbados is famous for its white, sandy beaches.	✓	
Barbados is the place to visit if you enjoy staying indoors.		✓
The Wilton Barbados Resort has 2 private beaches.	✓	
The Coconut Tree Hotel has 2 outdoor pools.		✓
White Sands Beach Resort has 4 restaurants.		✓
Barbados is well-known for eating afternoon tea.	✓	

Like this? Find more Activity Booklets here.

© Classroom Secrets Limited 2017

Section C

Complete this chart using information from the text.

Hotel	Cost	Facilities	Offers
Wilton Barbados Resort	£82	2 beaches, 5 restaurants, 3 outdoor pools, 1 big water slide, kids club, WiFi	Breakfast is included
Coconut Tree Hotel	£56	1 beach, 2 restaurants, 1 outdoor pool, soft play area, games room, sea views, WiFi	Free bathrobes
White Sands Beach Resort	£72	1 beach, 3 restaurants, 2 outdoor pools, dive and snorkel centre, horse riding, car and bike hire, WiFi	Book now and get 2 nights free

Section D

Find and copy a word that means the same as 'famous'.

well-known

Find and copy a word in the text that means the same as 'beautiful'.

stunning

Find and copy a word in the text that means the same as 'not public'.

private

Find and copy a word in the text that means the same as 'old'.

historic

Like this? Find more Activity Booklets here.

© Classroom Secrets Limited 2017

Dream Holidays – Packing Challenge

It's time to pack your bags. Choose 3 items for each bag that add up to the total weight as shown. You must include different items in each bag.

Section A

Choice of Items to Pack:

Item	Weight
shoes	4kg
t-shirts	5kg
shorts	8kg
dresses	4kg
jumpers	7kg
coat	8kg
underwear	3kg
swimwear	2kg
trousers	9kg
sun protection	1kg

Bag 1

Item	Weight
e.g. jumpers	7kg
e.g. shorts	8kg
e.g. t-shirts	5kg
Total weight: 20kg	

Bag 2

Item	Weight
e.g. trousers	9kg
e.g. coat	8kg
e.g. underwear	3kg
Total weight: 20kg	

Section B

Choice of Items to Pack:

Item	Weight
jackets	600g
t-shirts	300g
shorts	500g
caps	200g
wetsuit	400g
hoodie	200g
magazine	100g
towels	500g
snorkel and flippers	400g
snacks	300g

Bag 1

Item	Weight
e.g. shorts	500g
e.g. t-shirts	300g
e.g. caps	200g
Total weight: 1000g	

Bag 2

Item	Weight
e.g. jackets	600g
e.g. snacks	300g
e.g. magazine	100g
Total weight: 1000g	

Like this? Find more Activity Booklets here.

© Classroom Secrets Limited 2017

Find the combination of items that add up to the total weight as shown. You must include different items in each bag.

Section C

Choice of Items to Pack:

Item	Weight
trainers	450g
books	457g
flipflops	70g
caps	150g
sun cream	30g
shorts	346g
toiletries	745g
coat	270g
wetsuit	130g
towels	155g

Bag 1

Item	Weight
flipflops	70g
sun cream	30g
toiletries	745g
towels	155g
Total weight: 1000g	

Bag 2

Item	Weight
trainers	450g
caps	150g
coat	270g
wetsuit	130g
Total weight: 1000g	

Section D

Choice of Items to Pack:

Item	Weight
shoes	5640g
flippers and snorkel	1235g
trousers	3620g
shorts	1001g
hoodies	2650g
toiletries	1454g
coats	1956g
wetsuit	2023g
electrical items	475g
towels	2970g

Bag 1

Item	Weight
shoes	5640g
flippers and snorkel	1235g
hoodies	2650g
electrical items	475g
Total weight: 10,000g	

Bag 2

Item	Weight
trousers	3620g
toiletries	1454g
coats	1956g
towels	2970g
Total weight: 10,000g	

Like this? Find more Activity Booklets here.

© Classroom Secrets Limited 2017

Dream Holidays – Ordering Weights

Section A

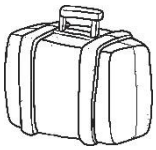

Order these weights from lightest to heaviest.

24g	15g	98g	11g	89g
11g	15g	24g	89g	98g
67g	78g	34g	43g	29g
29g	34g	43g	67g	78g
89g	99g	98g	79g	97g
79g	89g	97g	98g	99g
92g	29g	21g	12g	91g
12g	21g	29g	91g	92g

Section B

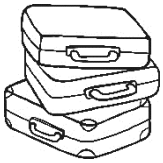

Order these weights from heaviest to lightest.

669g	876g	563g	345g	723g
876g	723g	669g	563g	345g
363g	636g	336g	663g	633g
663g	636g	633g	363g	336g
822g	228g	828g	882g	282g
882g	828g	822g	282g	228g
313g	131g	331g	113g	311g
331g	313g	311g	131g	113g

© Classroom Secrets Limited 2017

Section C

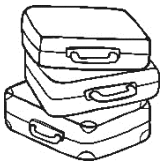

Order these weights from lightest to heaviest.

3425g	2345g	3245g	2435g	2453g
2345g	2435g	2453g	3245g	3425g
5655g	5665g	5565g	5556g	5656g
5556g	5565g	5655g	5656g	5665g
6660g	6606g	6060g	6006g	6600g
6006g	6060g	6600g	6606g	6660g
9919g	9911g	9991g	9119g	9191g
9119g	9191g	9911g	9919g	9991g

Section D

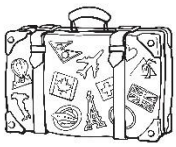

Order these weights from heaviest to lightest.

1kg	500g	1.5kg	900g	2kg
2kg	1.5kg	1kg	900g	500g
900g	2300g	1.8kg	1.1kg	1700g
2300g	1.8kg	1700kg	1.1kg	900g
1800g	7.6kg	2000g	6700g	1.9kg
7.6kg	6700g	2000g	1.9kg	1800g
9.9kg	5.6kg	6500g	9990g	10kg
10kg	9990g	9.9kg	6500g	5.6kg

Like this? Find more Activity Booklets here.

© Classroom Secrets Limited 2017

Dream Holidays - Compass Points

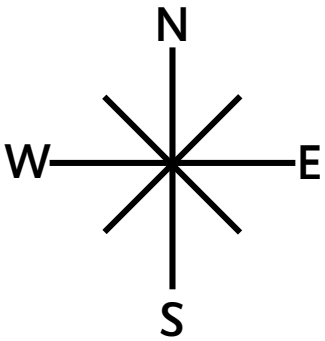

Use the compass to help you follow the directions below. Work out which direction you will end up facing facing.

Section A

Starting Direction	End Direction
Face north. Make a half turn clockwise.	south
Face north. Make a quarter turn clockwise.	east
Face north. Make a three quarter turn clockwise.	west
Face south. Make a half turn anti-clockwise.	north
Face west. Make a quarter turn anti-clockwise.	south

Section B

Starting Direction	End Direction
Face south. Turn 180 degrees clockwise.	north
Face east. Turn 90 degrees anti-clockwise.	north
Face north. Turn 270 degrees clockwise.	west
Face west. Turn 360 degrees anti-clockwise.	west
Face east. Turn 270 degrees anti-clockwise.	south

Like this? Find more Activity Booklets here.

© Classroom Secrets Limited 2017

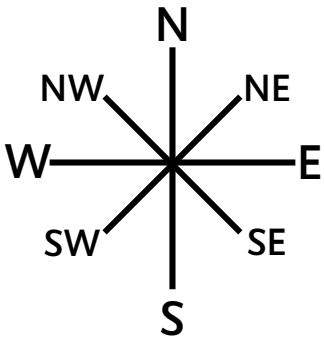

Use the compass to help you follow the directions below. Work out which direction you will end up facing facing.

Section C

Starting Direction	End Direction
Face north east. Turn 180 degrees clockwise.	south west
Face north west. Turn 360 degrees anti-clockwise.	north west
Face south east. Turn 90 degrees clockwise.	south west
Face south east. Turn 270 degrees clockwise.	north east
Face north east. Turn 270 degrees anti-clockwise.	south east

Section D

Starting Direction	End Direction
Face north. Turn 135 degrees clockwise.	south east
Face south west. Turn 45 degrees anti-clockwise.	south
Face north east. Turn 90 degrees anti-clockwise.	north west
Face south west. Turn 135 degrees anti-clockwise.	east
Face west. Turn 315 degrees clockwise.	south west

Like this? Find more Activity Booklets here.
© Classroom Secrets Limited 2017

Dream Holidays – Grid References

Section A

Place the letter in the correct place on the grid.

27							B
26		A					
25					F		
24							
23			C				
22							
21	D						E
	05	06	07	08	09	10	11

Letter	Grid Reference
A	0626
B	1127
C	0723
D	0521
E	1121
F	0925

Section B

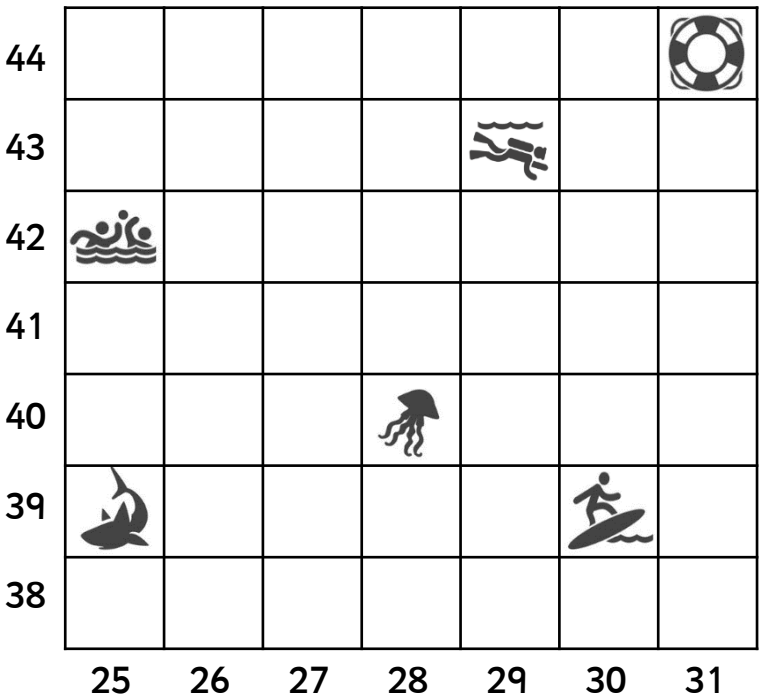

Write down the 4 figure grid reference for each symbol.

Symbol	Grid Reference
	2943
	2542
	3144
	2539
	2840
	3039

© Classroom Secrets Limited 2017

Like this? Find more Activity Booklets here.

Section C

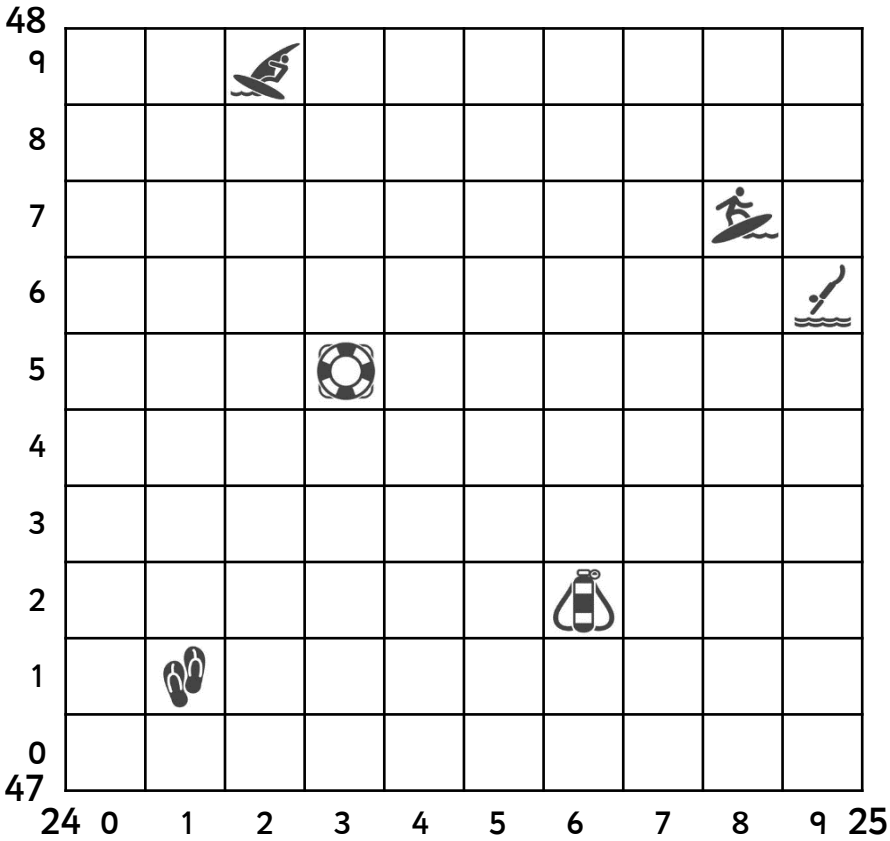

Write down the 6 figure grid reference for each symbol.

Symbol	Grid Reference
	243475
	248477
	242479
	249476
	241471
	246472

Section D

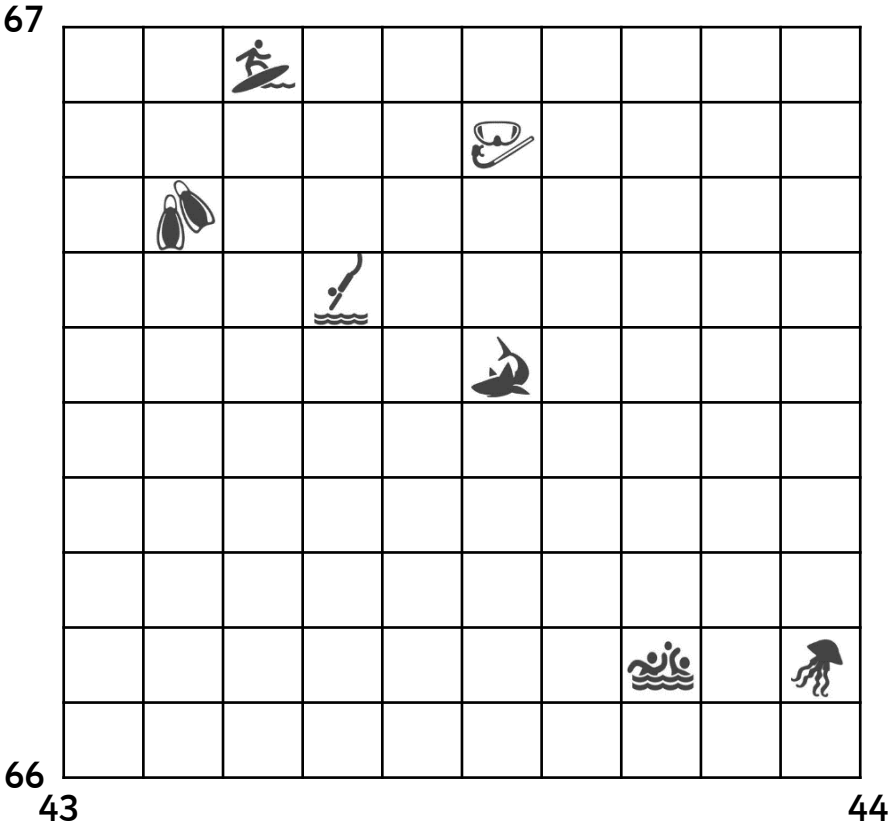

Write down the 6 figure grid reference for each symbol.

Symbol	Grid Reference
	436668
	437661
	439661
	432669
	431667
	433666
	435665

Like this? Find more Activity Booklets here.

© Classroom Secrets Limited 2017